Name _____ Date _____

10–2

Homework Practice

3MG1.3

Perimeter

Find the perimeter of each figure.

1.

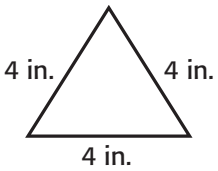

_____

2.

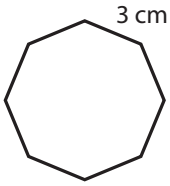

_____

3.

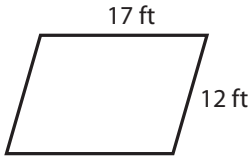

_____

4.

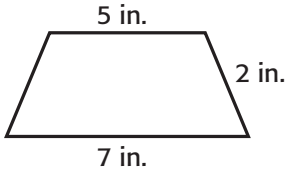

_____

5.

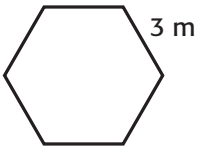

_____

6.

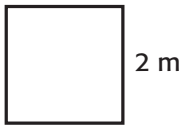

_____

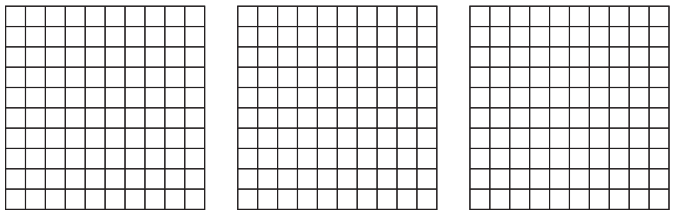

Using the grids, create a shape with the following perimeters.

7. 5 + 4 + 5 + 4

8. 6 + 2 + 7

9. 2 + 9 + 2 + 9

Solve. (Lesson 10–1)

10.

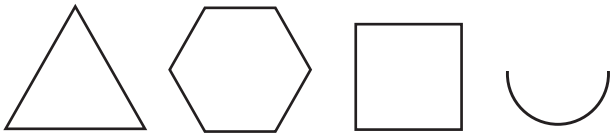

Which figure doesn't fit? Tell why.

_____

11. Is the sun a plane figure? Explain your answer.

_____

12. How many sides does an octagon have? _____

Copyright © Macmillan/McGraw-Hill, a division of The McGraw-Hill Companies, Inc.